1 More and 1 Less

Name: _____ Date: _____

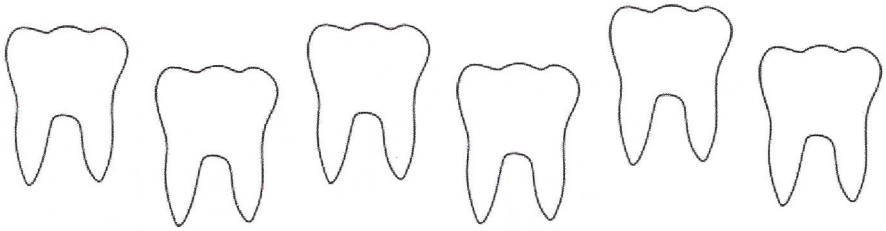

Count the items. Write the number that is one more.

_____

What number is one more?

5 ☐

What number is one less?

3 ☐

Fill in the missing numbers on the number line..

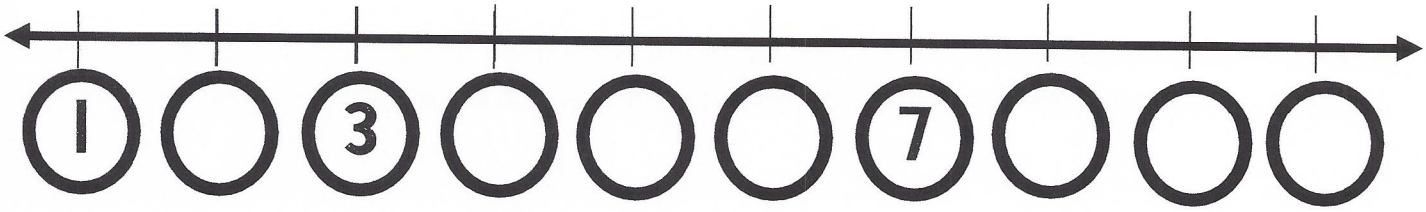

Review. Circle the correct number of items.

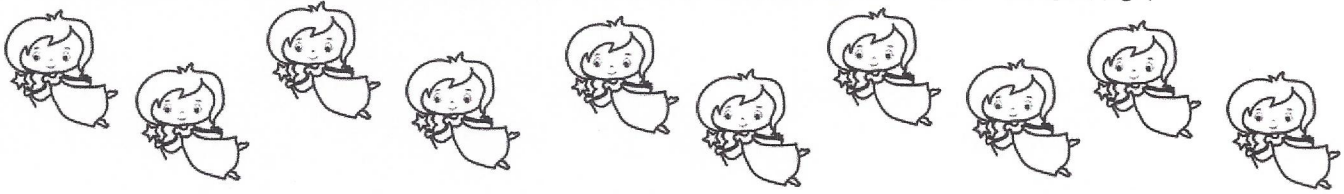

8 10 9