NAME: _____

Using the Dollar-Up Method, circle how many dollars you will need to give the cashier to buy each item.

1. 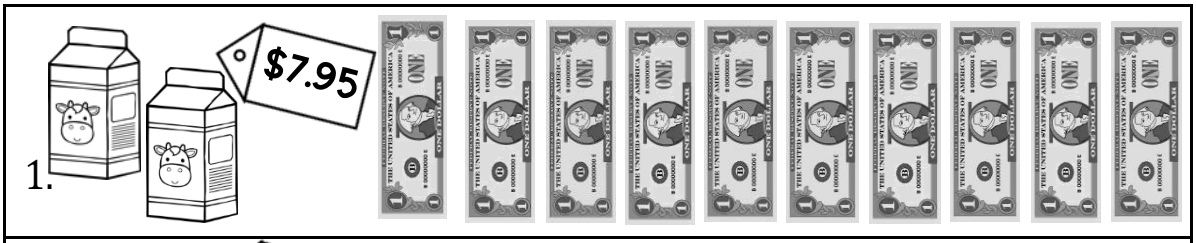

2. 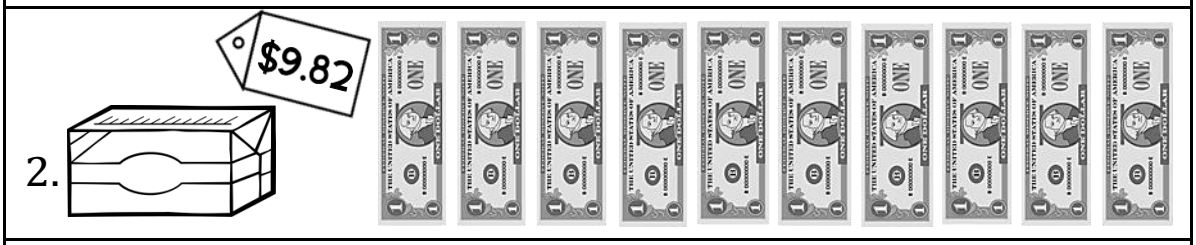

3. 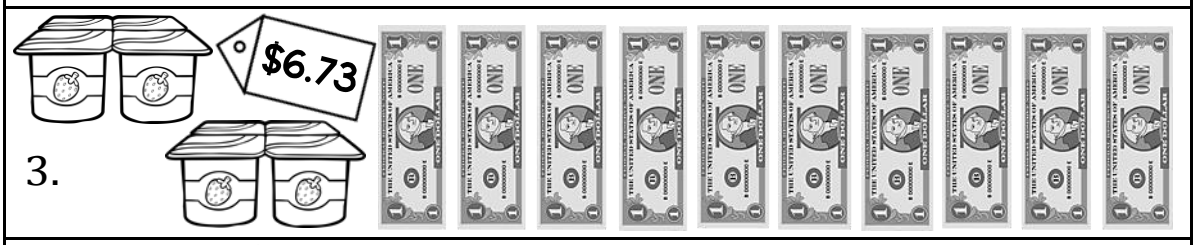

4. 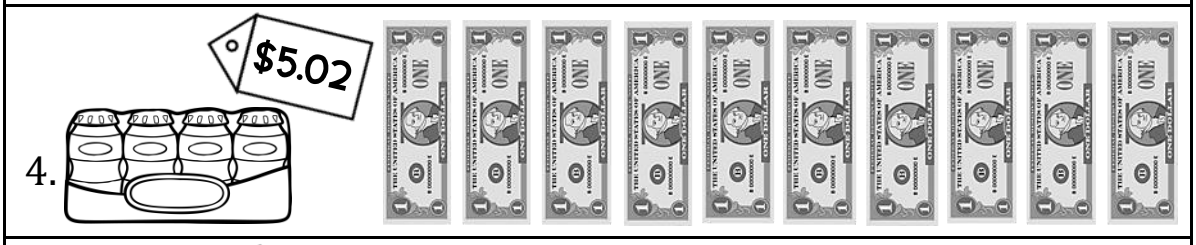

5. 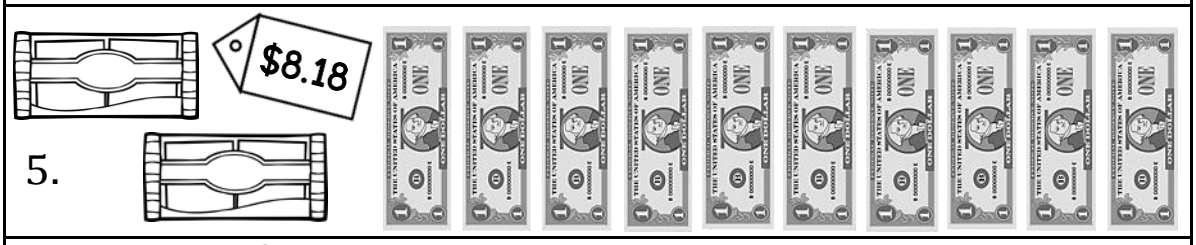

6. 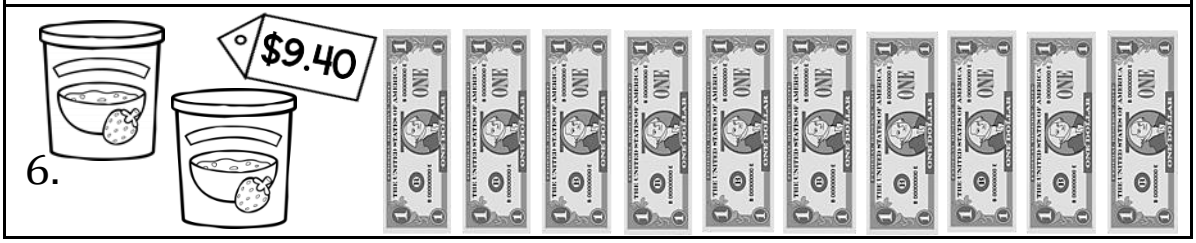