Dollar Up: Thursday 6/25/2020

Name:_____ Date:_____

Use the Dollar-Up Method to figure out how much you will give the cashier when you buy the items below.

$6.50

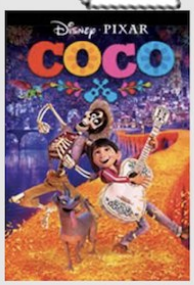


$7.23

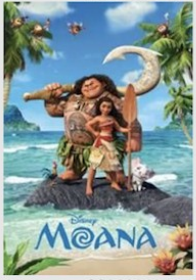


$1.95

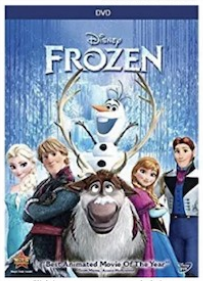


$8.33

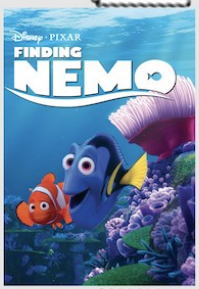


$5.52

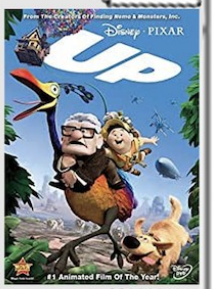


$6.31

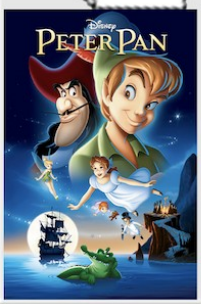


$2.22

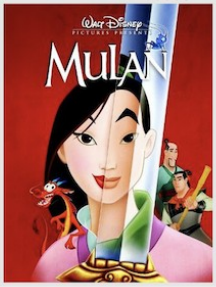


$0.95

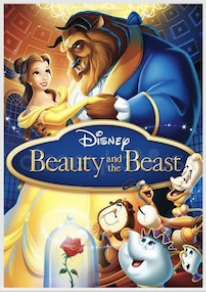


$13.07

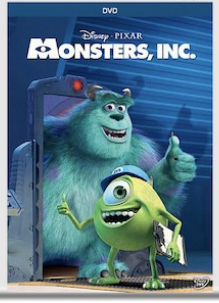


$15.30

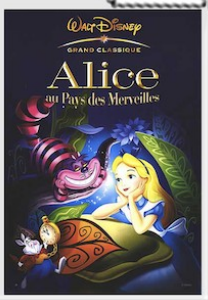


| | | | | | |
|---|---|---|---|---|---|
| 1. | 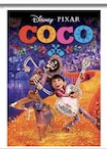 | I give the cashier: _____ | 6. | 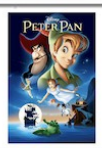 | I give the cashier: _____ |
| 2. | 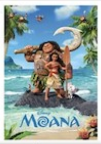 | I give the cashier: _____ | 7. | 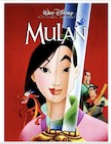 | I give the cashier: _____ |
| 3. | 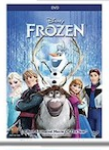 | I give the cashier: _____ | 8. | 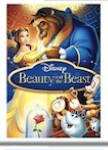 | I give the cashier: _____ |
| 4. | 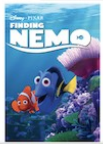 | I give the cashier: _____ | 9. | 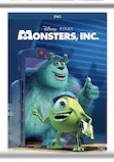 | I give the cashier: _____ |
| 5. | 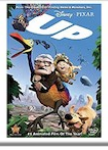 | I give the cashier: _____ | 10. | 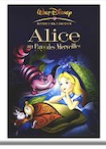 | I give the cashier: _____ |