Money Math: Wednesday 6/24/2020

Dimes and Cents

1 DIME is the same as **10 CENTS.**

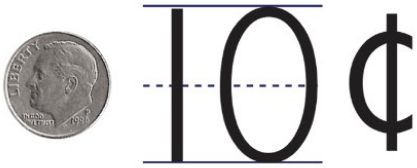

Count the **DIMES** and write the number of **CENTS** on each line.

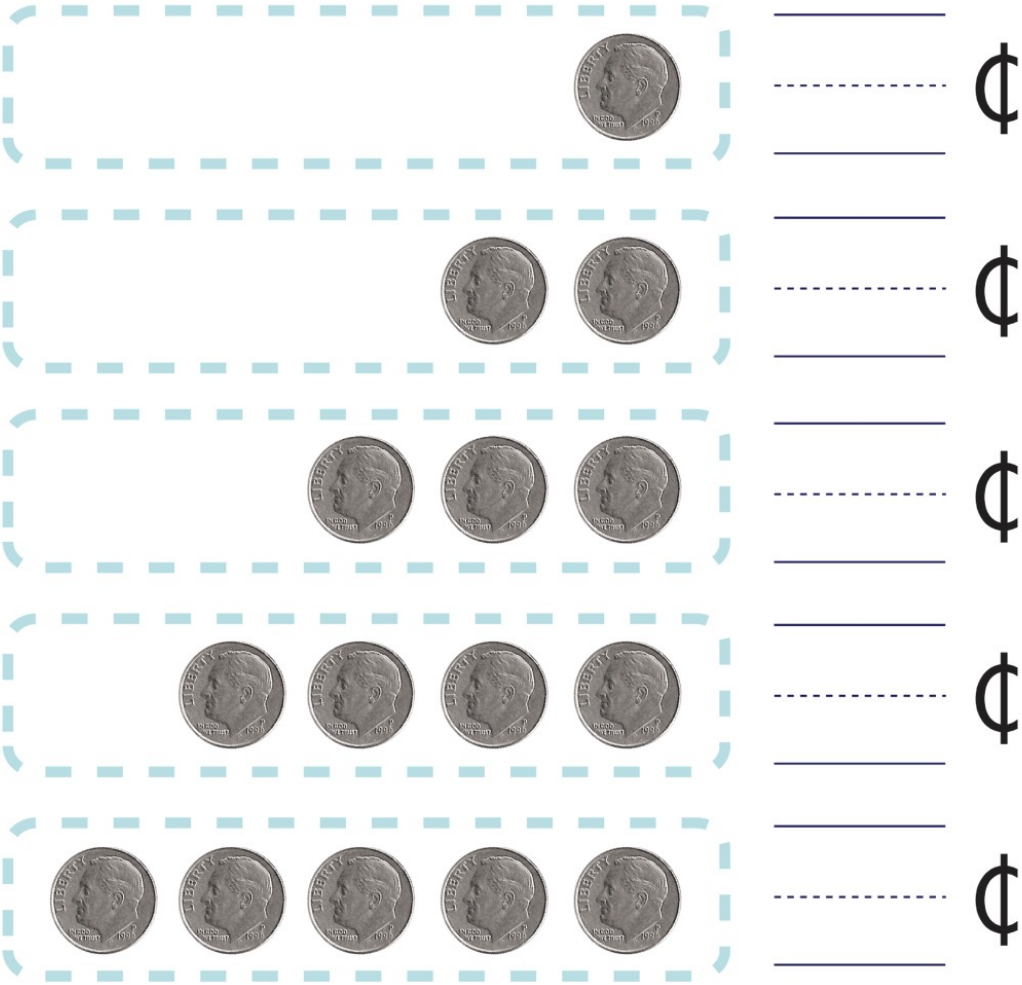

Copyright 2008-2009 Education.com

Created by : education.com
www.education.com/worksheets