Money Math: Wednesday 5/27/2020

Name:_____ Date:_____

Using the Dollar-Up Method, circle how many dollars you will need to give the cashier to buy each item.

1. 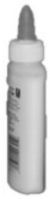 $1.25 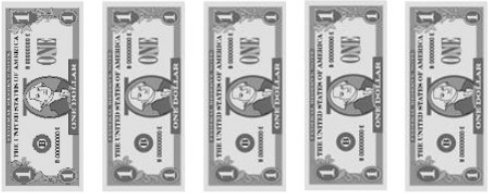

2. 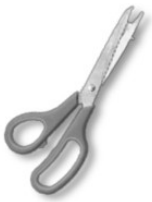 $2.75 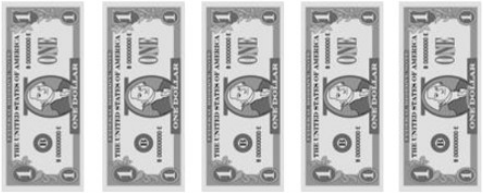

3. 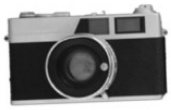 $4.19 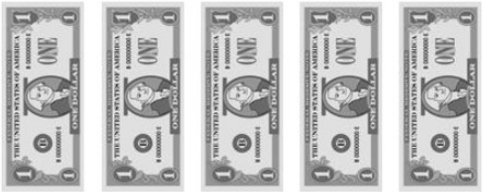

4. 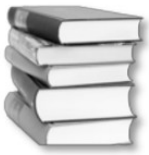 $4.85 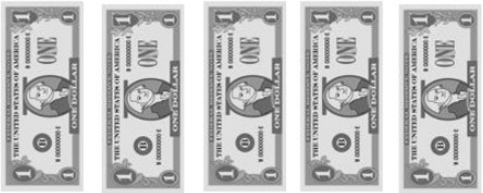

5. 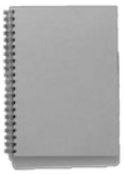 $3.49 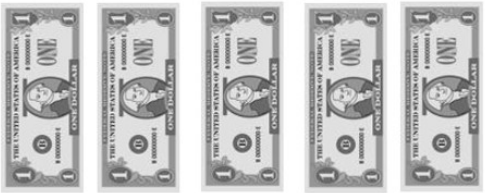

6. 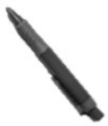 $0.15 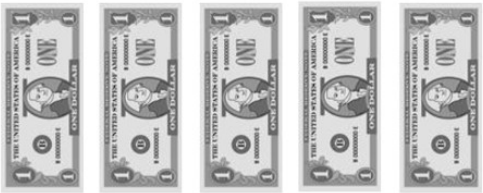