NAME: _____

Using the Dollar-Up Method, circle how many dollars you will need to give the cashier to buy each item.

1. 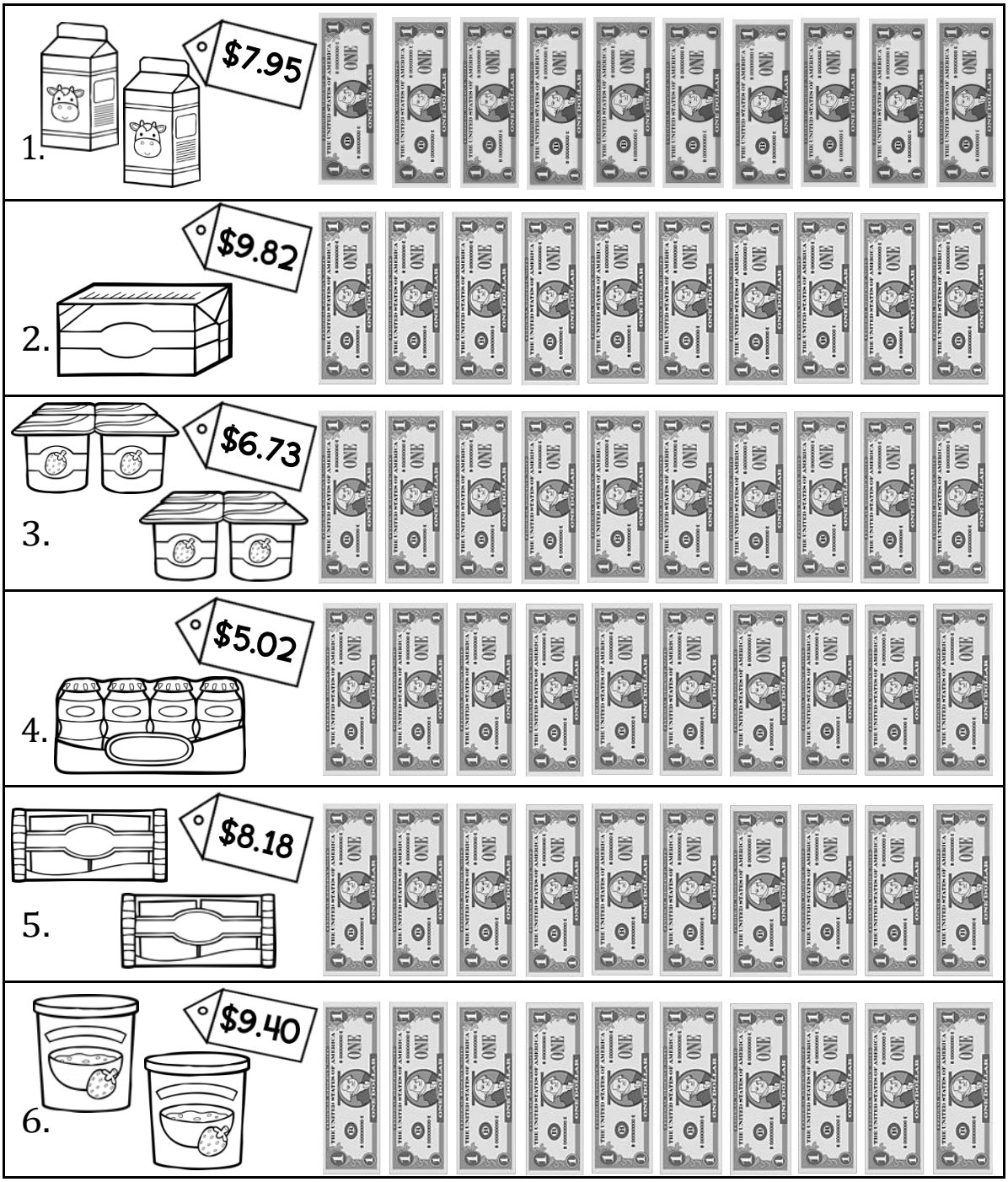