Name:_____ **Date:**_____

Telling Time

Draw the hands on the clock to show the time.

1.

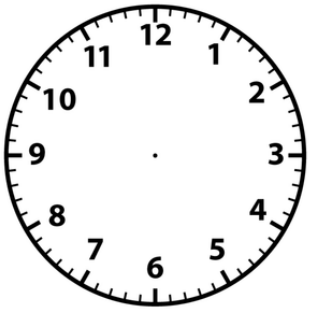

5:30

2.

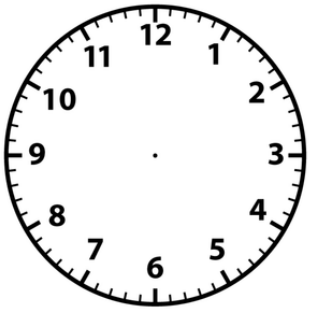

1:15

3.

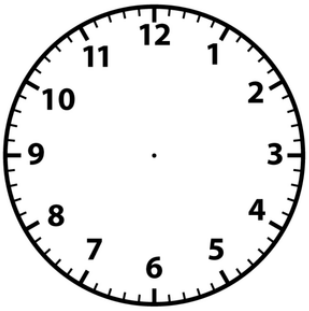

7:30

4.

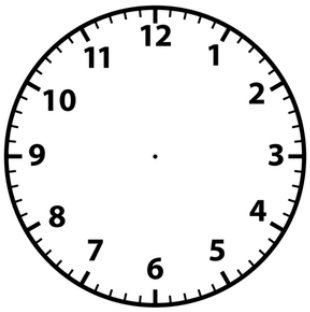

11:45

5.

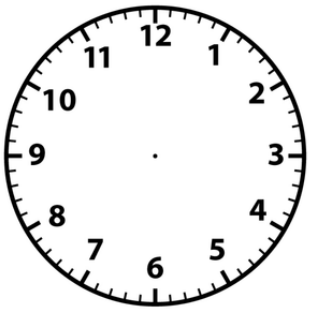

2:30

6.

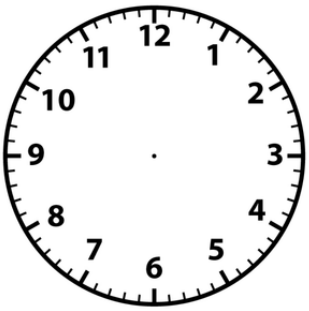

9:15

7.

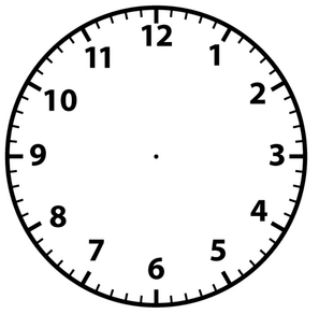

8:15

8.

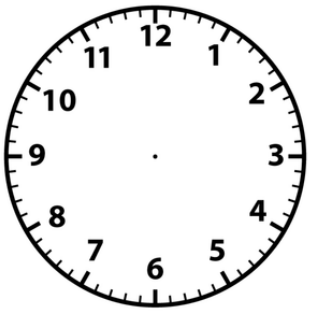

12:45

9.

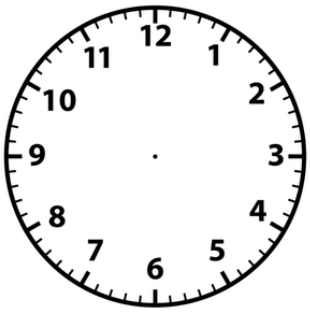

4:45